Master Maths 10 Worksheet 47
3 Dimensional Drawings

47

Name: _____

Example

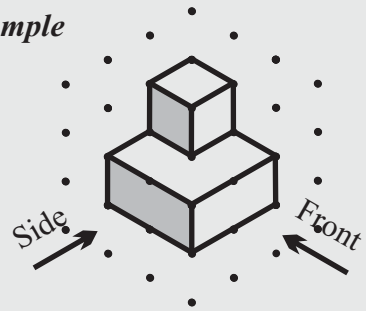

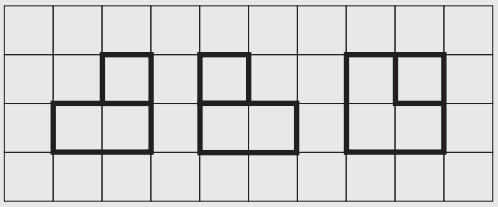

Front View Side View Top View

1. Draw the front, side and top views of this object.

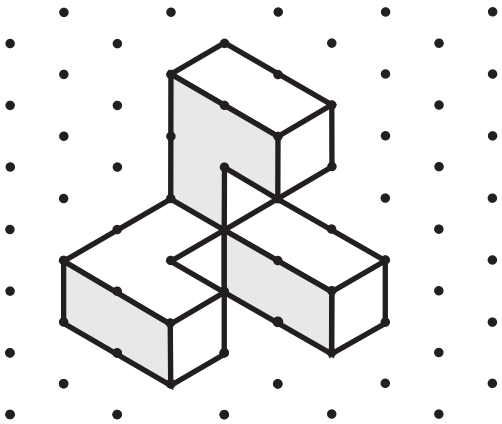

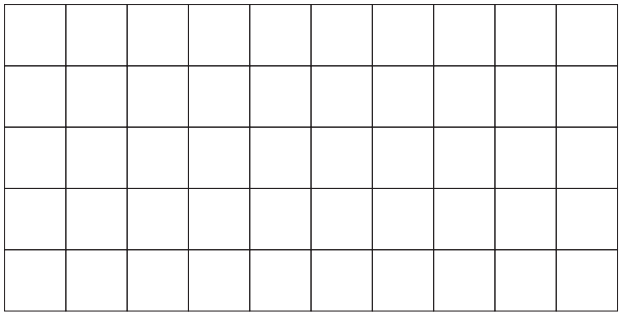

Front View Side View

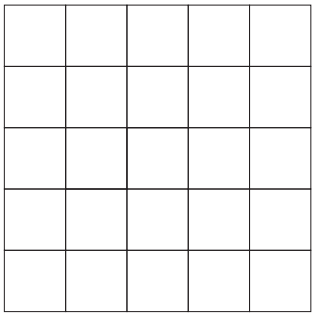

Top View

2. The front, side and top views of an object are shown below. Draw the object on the isometric dots below.

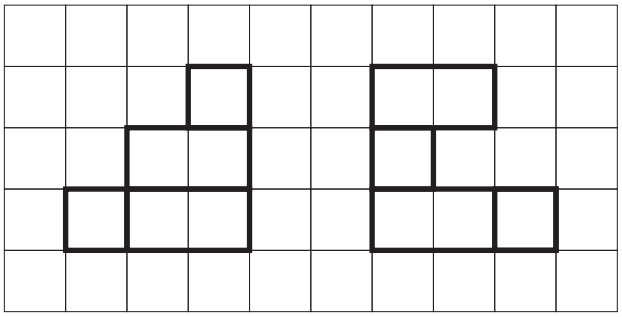

Front View Side View

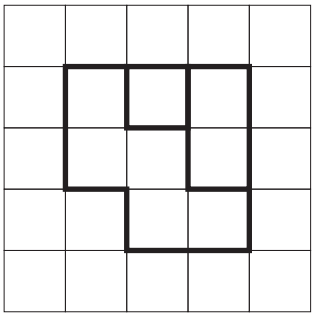

Top View

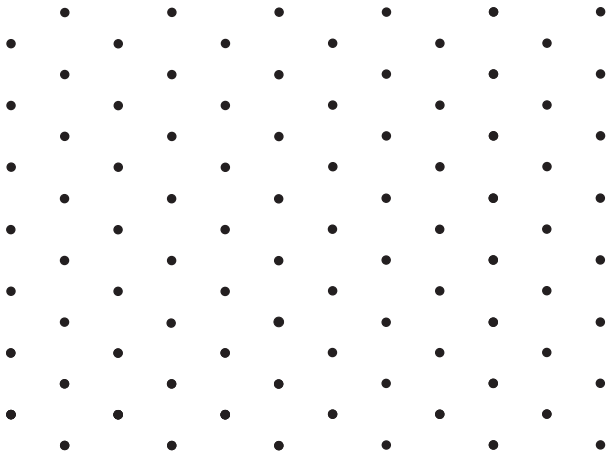

© LEADING EDUCATIONAL RESOURCES